PLATINUM
BUSINESS ACADEMY
0777898626

Cambridge
O Level

Cambridge International Examinations
Cambridge Ordinary Level

CHEMISTRY **5070/12**

Paper 1 Multiple Choice **May/June 2018**

1 hour

Additional Materials: Multiple Choice Answer Sheet
Soft clean eraser
Soft pencil (type B or HB is recommended)

7175043831

READ THESE INSTRUCTIONS FIRST

Write in soft pencil.
Do not use staples, paper clips, glue or correction fluid.
Write your name, Centre number and candidate number on the Answer Sheet in the spaces provided unless this has been done for you.
DO **NOT** WRITE IN ANY BARCODES.

There are **forty** questions on this paper. Answer **all** questions. For each question there are four possible answers **A**, **B**, **C** and **D**.
Choose the **one** you consider correct and record your choice in **soft pencil** on the separate Answer Sheet.

Read the instructions on the Answer Sheet very carefully.

Each correct answer will score one mark. A mark will not be deducted for a wrong answer.
Any rough working should be done in this booklet.
A copy of the Periodic Table is printed on page 16.
Electronic calculators may be used.

This document consists of **16** printed pages.

© UCLES 2018

CAMBRIDGE
International Examinations

[Turn over

PLATINUM BUSINESS ACADEMY
0777898626

1 A student wants to show that the rate of the reaction between calcium carbonate and dilute hydrochloric acid doubles for every 10 °C rise in temperature.

The method the student uses is to measure the volume of carbon dioxide released.

The student has a Bunsen burner and a gas syringe.

What other essential apparatus must the student use?

A balance, burette, pipette, measuring cylinder

B balance, measuring cylinder, clock, thermometer

C burette, pipette, clock, thermometer

D pipette, measuring cylinder, clock, thermometer

2 Which mixture can be separated into its components by adding water, stirring and filtering?

A calcium carbonate and sodium chloride

B magnesium and iron

C sodium chloride and copper(II) sulfate

D sulfuric acid and hydrochloric acid

3 Which row gives the correct tests to identify both ammonia and sulfur dioxide?

	test to identify ammonia	test to identify sulfur dioxide
A	damp blue litmus paper	acidified potassium manganate(VII)
B	damp blue litmus paper	damp red litmus paper
C	damp red litmus paper	acidified potassium manganate(VII)
D	damp red litmus paper	damp blue litmus paper

© UCLES 2018

PLATINUM BUSINESS ACADEMY
0777898626

4

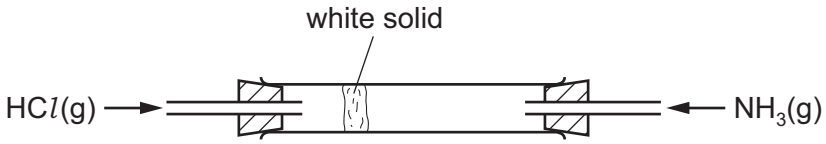

Two gases, ammonia and hydrogen chloride, at an equal pressure, are allowed to enter the apparatus shown.

After a time, a white solid forms on the inside of the tube.

Which statements explain why a white solid forms in the position shown?

1 Ammonia and hydrogen chloride react to form solid ammonium chloride.

2 Ammonia diffuses faster than hydrogen chloride.

3 Ammonia has a lower relative molecular mass than hydrogen chloride.

A 1, 2 and 3 **B** 1 and 2 only **C** 1 only **D** 2 and 3 only

5 The atomic number of cerium, Ce, is 58. A Ce^{4+} ion has 140 nucleons in its nucleus.

How many protons, neutrons, and electrons are there in one Ce^{4+} ion?

	protons	neutrons	electrons
A	58	82	54
B	58	82	62
C	82	58	54
D	82	58	62

6

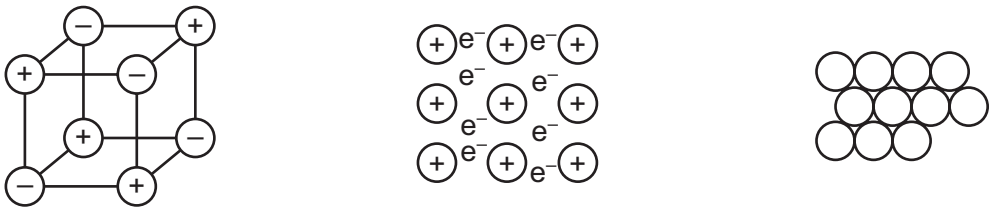

The diagrams show the arrangement of particles in three **solids**: X, Y and Z. The three solids are krypton, potassium and sodium chloride.

X Y Z

Which row correctly identifies X, Y and Z?

	X	Y	Z
A	krypton	potassium	sodium chloride
B	krypton	sodium chloride	potassium
C	sodium chloride	krypton	potassium
D	sodium chloride	potassium	krypton

PLATINUM BUSINESS ACADEMY
0777898626

7 Which statement about solid calcium chloride is correct?

A It conducts electricity.

B It has a low melting point.

C It has an ionic lattice structure.

D It is insoluble in water.

8

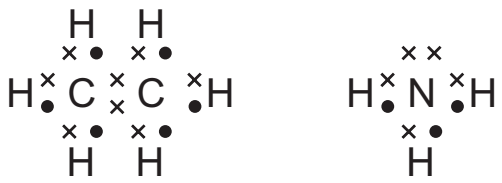

Ethane, C_2H_6, and ammonia, NH_3, are covalent compounds.

The dot-and-cross diagrams of these compounds are shown.

Which statements are correct?

1 A molecule of ethane contains twice as many hydrogen atoms as a molecule of ammonia.

2 An unreacted nitrogen atom has five outer electrons.

3 In a molecule of ethane, the bond between the carbon atoms is formed by sharing two electrons, one from each carbon atom.

A 1, 2 and 3 **B** 1 and 2 only **C** 1 and 3 only **D** 2 and 3 only

9 Which statement about the structure or bonding of metals is correct?

A A metal lattice consists of atoms in a ‘sea of electrons’.

B Electrons in a metal move randomly through the lattice.

C Metals are malleable because the particles present are mobile.

D The ions in a metal move when positive and negative electrodes are attached.

10 When 1 volume of gas **R** reacts with exactly 5 volumes of oxygen, it forms carbon dioxide and water only.

What is **R**?

A butane, C_4H_{10}

B ethane, C_2H_6

C methane, CH_4

D propane, C_3H_8

PLATINUM BUSINESS ACADEMY
0777898626

11 The relative molecular mass of a compound is 166.

What is a possible molecular formula of this compound?

A $C_4H_3O_2$ **B** $C_6H_4O_4$ **C** $C_6H_8O_2$ **D** $C_8H_6O_4$

12 A mass of 63 g of potassium manganate(VII), $KMnO_4$, is needed for the complete oxidation of 23 g of ethanol, C_2H_5OH, under acidic conditions.

How many moles of ethanol can be completely oxidised by one mole of potassium manganate(VII) under these conditions?

A 0.37 **B** 0.80 **C** 1.00 **D** 1.25

13

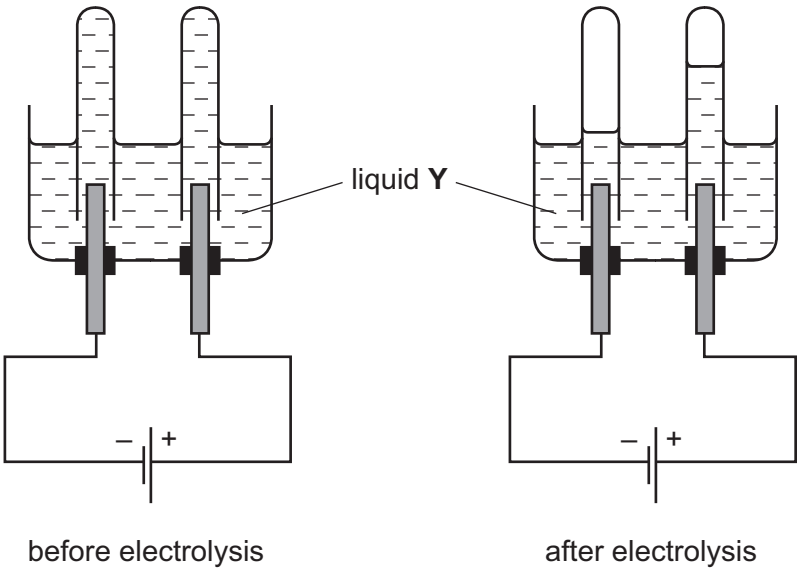

The diagrams show an electrolysis experiment using inert electrodes.

What could liquid **Y** be?

A aqueous copper(II) sulfate

B concentrated aqueous sodium chloride

C dilute sulfuric acid

D ethanol

PLATINUM BUSINESS ACADEMY
0777898626

14 Magnesium can be produced by the electrolysis of molten magnesium chloride, $MgCl_2$.

What are the products formed at the anode and at the cathode during the electrolysis of molten magnesium chloride?

	anode	cathode
A	chlorine	hydrogen
B	chlorine	magnesium
C	magnesium	chlorine
D	oxygen	hydrogen

15

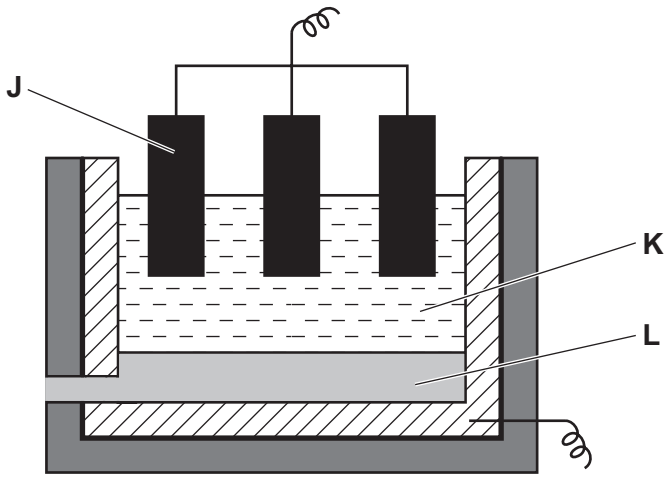

The diagram shows apparatus that can be used to extract aluminium from its ore.

What are **J**, **K** and **L**?

	J	**K**	**L**
A	negative electrode	aluminium oxide + cryolite	aluminium
B	negative electrode	cryolite	aluminium oxide
C	positive electrode	aluminium oxide	cryolite
D	positive electrode	aluminium oxide + cryolite	aluminium

PLATINUM BUSINESS ACADEMY
0777898626

16

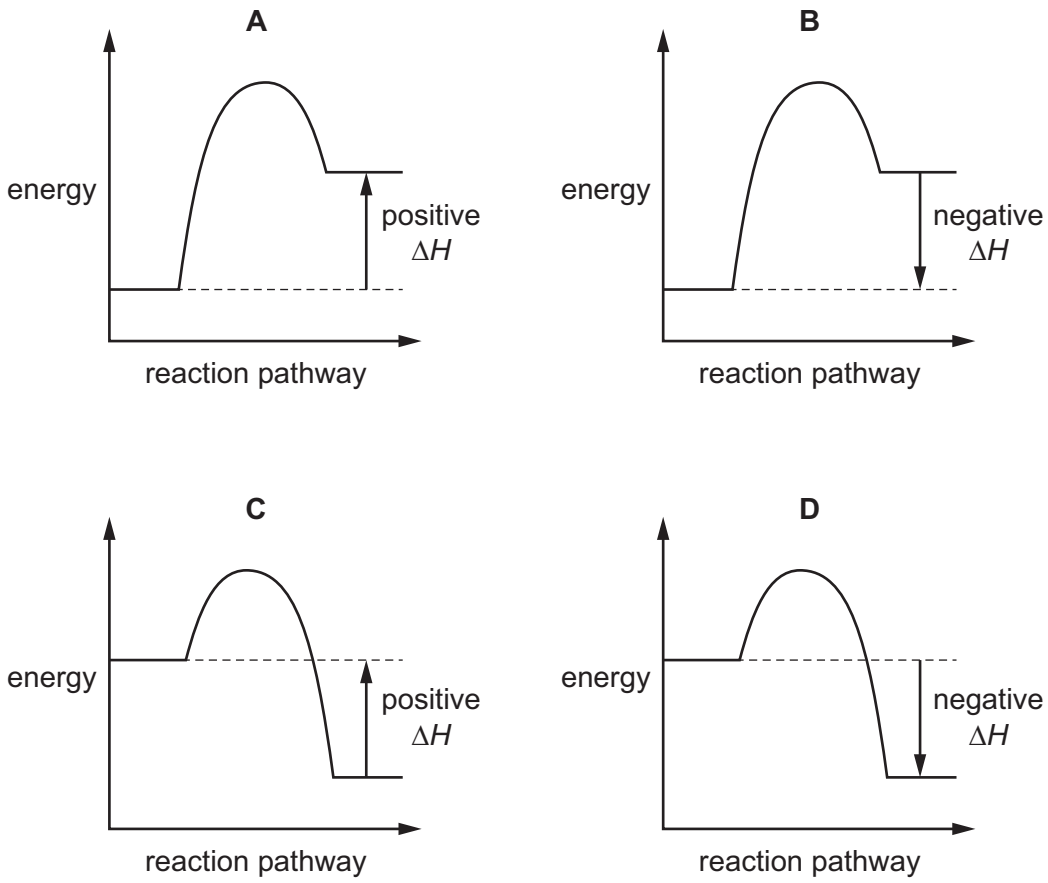

A reaction is exothermic.

Which diagram shows the correct energy profile diagram for the reaction and the correct enthalpy change?

17 Which fraction of petroleum (crude oil) is used as a fuel in aircraft engines?

A bitumen

B naphtha

C paraffin (kerosene)

D petrol (gasoline)

PLATINUM BUSINESS ACADEMY
0777898626

18 The equation for photosynthesis is shown.

$$6CO_2 + 6H_2O \rightarrow 6O_2 + C_6H_{12}O_6$$

Which statement about photosynthesis is correct?

A It has a negative enthalpy change.

B It is catalysed by the presence of yeast.

C The products of photosynthesis are oxygen and starch.

D It occurs in green leaves.

19

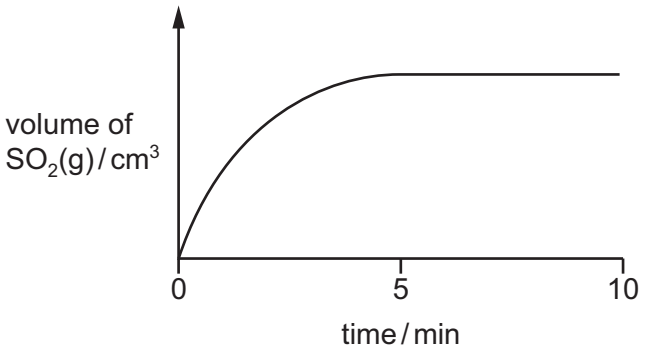

Compound **X** reacts with an acid to produce sulfur dioxide gas.

A sample of **X** is placed in a flask and acid is added. The sulfur dioxide produced is collected and its volume is measured at various times.

A graph of the results is plotted.

Which statement about this experiment is correct?

A The gas can be collected by displacing water from a measuring cylinder.

B The mass of the reaction flask and its contents decreases as the reaction proceeds.

C The rate of the reaction increases as time increases.

D The reaction is still proceeding after eight minutes.

20 Which reactions involve oxidation and reduction?

1 chlorine gas reacting with aqueous potassium iodide

2 dilute sulfuric acid reacting with magnesium

3 dilute hydrochloric acid reacting with aqueous sodium hydroxide

A 1, 2 and 3 **B** 1 and 2 only **C** 1 and 3 only **D** 2 and 3 only

PLATINUM BUSINESS ACADEMY
0777898626

21 Nitrogen reacts with oxygen in an equilibrium reaction.

$$N_2(g) + O_2(g) \rightleftharpoons 2NO(g) \qquad \Delta H = +170\,kJ/mol$$

When the reaction is at equilibrium, which statement is correct?

A The concentration of nitrogen present will change with time.

B The forward and backward reactions are taking place at the same rate.

C The forward reaction releases heat energy.

D There are more molecules on the left hand side of the equation than on the right.

22 Lead(II) oxide, PbO, reacts with dilute nitric acid, neutralising the acid. Lead(II) oxide also reacts with aqueous sodium hydroxide, neutralising the alkali.

Which word best describes lead(II) oxide?

A acidic

B alkaline

C amphoteric

D basic

23 Which pair of reagents are most suitable for the laboratory preparation of copper(II) chloride?

A aqueous copper(II) nitrate and aqueous sodium chloride

B copper and chlorine

C copper and dilute hydrochloric acid

D copper(II) oxide and dilute hydrochloric acid

24 The compounds shown can be used as nitrogenous fertilisers.

Which compound has the lowest percentage by mass of nitrogen?

A $(NH_2)_2CO$ [M_r: 60]

B $(NH_4)_2SO_4$ [M_r: 132]

C $(NH_4)_3PO_4$ [M_r: 149]

D NH_4NO_3 [M_r: 80]

PLATINUM BUSINESS ACADEMY
0777898626

25

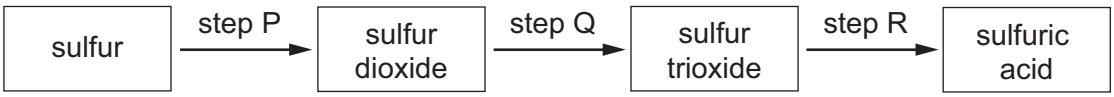

The diagram shows three steps in the manufacture of sulfuric acid.

In which steps is a catalyst used?

A P, Q and R **B** Q and R only **C** Q only **D** R only

26 Indium (proton number 49) is in Group III of the Periodic Table. Antimony (proton number 51) is in Group V of the Periodic Table.

Which statement comparing indium and antimony is correct?

A Antimony has more metallic character and more valency electrons per atom than indium.

B Antimony has more metallic character; indium has more valency electrons per atom.

C Indium has more metallic character; antimony has more valency electrons per atom.

D Indium has more metallic character and more valency electrons per atom than antimony.

27

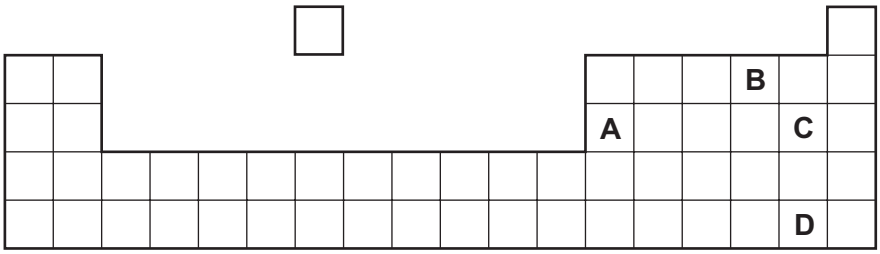

The positions of four elements are shown on the outline of part of the Periodic Table.

Which element is a solid non-metal at r.t.p.?

28 Three elements each show oxidation states of +2 and +3.

To which part of the Periodic Table do these elements belong?

A Group II

B Group III

C Group V

D transition metals

PLATINUM BUSINESS ACADEMY
0777898626

29 Brass is an alloy.

Which statement about brass is correct?

A It contains a sea of electrons.

B It contains positive and negative ions which are free to move.

C It is a compound of a metal and a non-metal.

D It is a compound of two or more metals.

30 Copper(II) oxide reacts with carbon when heated.

$$2CuO + C \rightarrow 2Cu + CO_2$$

Which statement about this reaction is correct?

A Carbon is the oxidising agent.

B Carbon is the reducing agent.

C Copper(II) oxide is oxidised.

D Copper(II) oxide is the reducing agent.

31

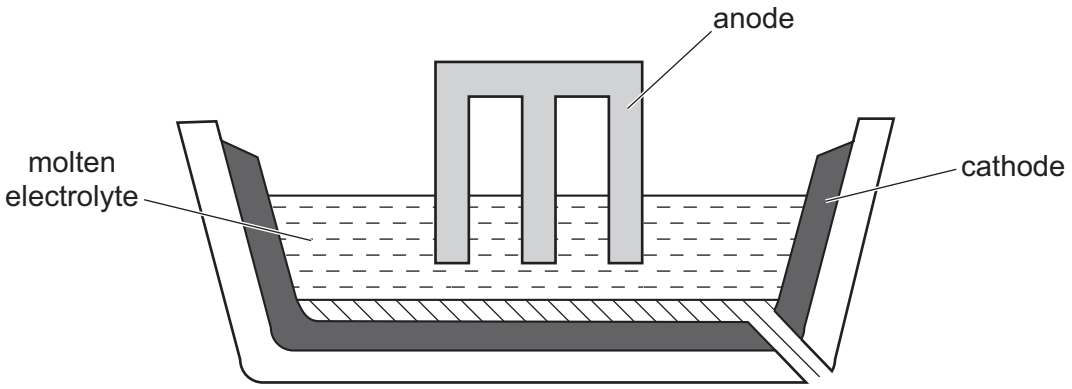

The diagram shows a cell that can be used to extract a metal from its oxide.

Molten aluminium oxide, copper(II) oxide, lead(II) oxide and magnesium oxide are each electrolysed in separate cells. Each cell receives the same number of electrons.

Which statement is correct?

A All the metals can also be extracted from their oxides using coke.

B The anode and cathode should be made of the metal being extracted.

C The pure metal is always produced at the cathode.

D The same mass of each metal is formed.

PLATINUM
BUSINESS ACADEMY
0777898626

32 Iron is obtained in the blast furnace from the ore haematite.

Which process takes place in the blast furnace?

A Calcium carbonate is used to remove acidic impurities.

B Coke is reduced to carbon dioxide.

C Haematite is oxidised by carbon monoxide.

D Haematite undergoes thermal decomposition.

33 Aircraft manufacture requires a metal that:

1 has a relatively low density

2 is resistant to corrosion.

Which of these conditions does aluminium satisfy?

A 1 and 2

B 1 only

C 2 only

D neither 1 nor 2

34 Which pair of gases are both non-acidic?

A ammonia and methane

B carbon dioxide and ammonia

C methane and nitrogen dioxide

D nitrogen dioxide and carbon dioxide

35 Seawater is desalinated to make it drinkable.

What is the main substance removed by desalination?

A detergent

B fertiliser

C sewage

D sodium chloride

© UCLES 2018

PLATINUM
BUSINESS ACADEMY
0777898626

36 Which diagram shows a branched-chain isomer of butane?

A

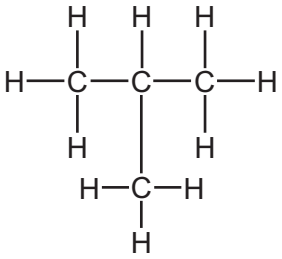

B

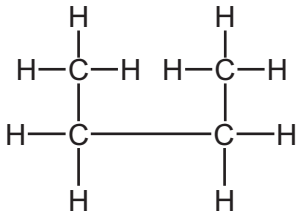

C

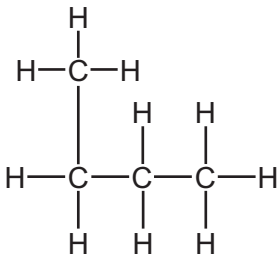

D

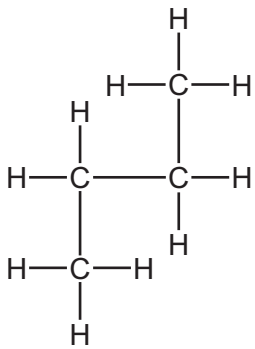

37 A straight-chain alkene, C_4H_8, undergoes an addition reaction with bromine.

What is the possible structure of the product?

A $CH_3CHBrCH_2CH_2Br$

B $CH_3CHBrCHBrCH_3$

C $CH_2BrCH_2CH_2CH_2Br$

D $CH_3CH_2CH_2CH_2Br$

PLATINUM BUSINESS ACADEMY
0777898626

38

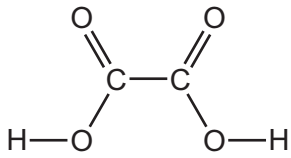

The diagram shows the structure of oxalic acid.

oxalic acid

Which alcohol is oxidised to form oxalic acid?

A

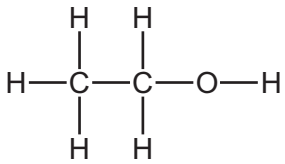

B

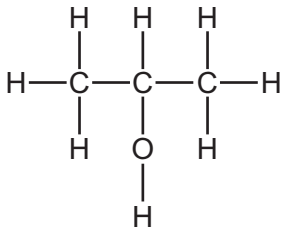

C

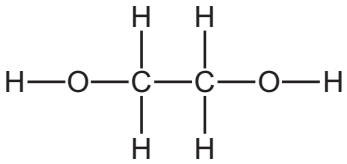

D

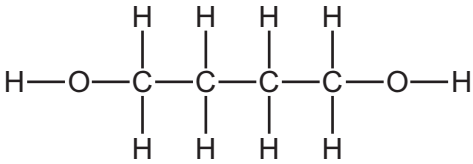

39 Some properties of compound **J** are listed.

- It reacts with potassium carbonate to produce carbon dioxide.
- It reacts with ethanol to produce a sweet-smelling liquid.
- It reacts with sodium hydroxide to produce a salt.

What is a possible identity of **J**?

A ethanoic acid

B ethanol

C ethyl ethanoate

D ethyl methanoate

PLATINUM
BUSINESS ACADEMY
0777898626

40

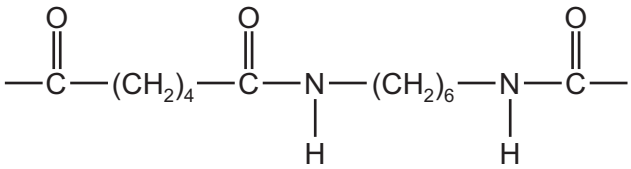

The diagram shows the formula of nylon.

From which compounds could nylon be made?

A $HO_2C–(CH_2)_6–CO_2H$ and $H_2N–(CH_2)_6–NH_2$

B $HO_2C–(CH_2)_4–CO_2H$ and $H_2N–(CH_2)_4–NH_2$

C $HO_2C–(CH_2)_4–CO_2H$ and $H_2N–(CH_2)_6–NH_2$

D $HO_2C–(CH_2)_6–CO_2H$ and $H_2N–(CH_2)_4–NH_2$

Permission to reproduce items where third-party owned material protected by copyright is included has been sought and cleared where possible. Every reasonable effort has been made by the publisher (UCLES) to trace copyright holders, but if any items requiring clearance have unwittingly been included, the publisher will be pleased to make amends at the earliest possible opportunity.

To avoid the issue of disclosure of answer-related information to candidates, all copyright acknowledgements are reproduced online in the Cambridge International Examinations Copyright Acknowledgements Booklet. This is produced for each series of examinations and is freely available to download at www.cie.org.uk after the live examination series.

Cambridge International Examinations is part of the Cambridge Assessment Group. Cambridge Assessment is the brand name of University of Cambridge Local Examinations Syndicate (UCLES), which is itself a department of the University of Cambridge.

© UCLES 2018

The Periodic Table of Elements

Key

atomic number
atomic symbol
name
relative atomic mass

Group I	Group II											Group III	Group IV	Group V	Group VI	Group VII	Group VIII
							1 **H** hydrogen 1										2 **He** helium 4
3 **Li** lithium 7	4 **Be** beryllium 9											5 **B** boron 11	6 **C** carbon 12	7 **N** nitrogen 14	8 **O** oxygen 16	9 **F** fluorine 19	10 **Ne** neon 20
11 **Na** sodium 23	12 **Mg** magnesium 24											13 **Al** aluminium 27	14 **Si** silicon 28	15 **P** phosphorus 31	16 **S** sulfur 32	17 **Cl** chlorine 35.5	18 **Ar** argon 40
19 **K** potassium 39	20 **Ca** calcium 40	21 **Sc** scandium 45	22 **Ti** titanium 48	23 **V** vanadium 51	24 **Cr** chromium 52	25 **Mn** manganese 55	26 **Fe** iron 56	27 **Co** cobalt 59	28 **Ni** nickel 59	29 **Cu** copper 64	30 **Zn** zinc 65	31 **Ga** gallium 70	32 **Ge** germanium 73	33 **As** arsenic 75	34 **Se** selenium 79	35 **Br** bromine 80	36 **Kr** krypton 84
37 **Rb** rubidium 85	38 **Sr** strontium 88	39 **Y** yttrium 89	40 **Zr** zirconium 91	41 **Nb** niobium 93	42 **Mo** molybdenum 96	43 **Tc** technetium –	44 **Ru** ruthenium 101	45 **Rh** rhodium 103	46 **Pd** palladium 106	47 **Ag** silver 108	48 **Cd** cadmium 112	49 **In** indium 115	50 **Sn** tin 119	51 **Sb** antimony 122	52 **Te** tellurium 128	53 **I** iodine 127	54 **Xe** xenon 131
55 **Cs** caesium 133	56 **Ba** barium 137	57–71 lanthanoids	72 **Hf** hafnium 178	73 **Ta** tantalum 181	74 **W** tungsten 184	75 **Re** rhenium 186	76 **Os** osmium 190	77 **Ir** iridium 192	78 **Pt** platinum 195	79 **Au** gold 197	80 **Hg** mercury 201	81 **Tl** thallium 204	82 **Pb** lead 207	83 **Bi** bismuth 209	84 **Po** polonium –	85 **At** astatine –	86 **Rn** radon –
87 **Fr** francium –	88 **Ra** radium –	89–103 actinoids	104 **Rf** rutherfordium –	105 **Db** dubnium –	106 **Sg** seaborgium –	107 **Bh** bohrium –	108 **Hs** hassium –	109 **Mt** meitnerium –	110 **Ds** darmstadtium –	111 **Rg** roentgenium –	112 **Cn** copernicium –		114 **Fl** flerovium –		116 **Lv** livermorium –		

lanthanoids	57 **La** lanthanum 139	58 **Ce** cerium 140	59 **Pr** praseodymium 141	60 **Nd** neodymium 144	61 **Pm** promethium –	62 **Sm** samarium 150	63 **Eu** europium 152	64 **Gd** gadolinium 157	65 **Tb** terbium 159	66 **Dy** dysprosium 163	67 **Ho** holmium 165	68 **Er** erbium 167	69 **Tm** thulium 169	70 **Yb** ytterbium 173	71 **Lu** lutetium 175
actinoids	89 **Ac** actinium –	90 **Th** thorium 232	91 **Pa** protactinium 231	92 **U** uranium 238	93 **Np** neptunium –	94 **Pu** plutonium –	95 **Am** americium –	96 **Cm** curium –	97 **Bk** berkelium –	98 **Cf** californium –	99 **Es** einsteinium –	100 **Fm** fermium –	101 **Md** mendelevium –	102 **No** nobelium –	103 **Lr** lawrencium –

The volume of one mole of any gas is 24 dm^3 at room temperature and pressure (r.t.p.).

PLATINUM BUSINESS ACADEMY
0777898626