PLATINUM
BUSINESS ACADEMY
0777898626

Cambridge International AS & A Level

Cambridge International Examinations
Cambridge International Advanced Subsidiary and Advanced Level

CANDIDATE NAME	

CENTRE NUMBER						CANDIDATE NUMBER					

0723672802

BIOLOGY **9700/32**

Paper 3 Advanced Practical Skills 2 **May/June 2016**

2 hours

Candidates answer on the Question Paper.

Additional Materials: As listed in the Confidential Instructions.

READ THESE INSTRUCTIONS FIRST

Write your Centre number, candidate number and name on all the work you hand in.
Write in dark blue or black pen.
You may use an HB pencil for any diagrams or graphs.
Do **not** use staples, paper clips, glue or correction fluid.
DO **NOT** WRITE IN ANY BARCODES.

Answer **all** questions.

Electronic calculators may be used.
You may lose marks if you do not show your working or if you do not use appropriate units.

At the end of the examination, fasten all your work securely together.
The number of marks is given in brackets [ ] at the end of each question or part question.

For Examiner's Use	
1	
2	
Total	

This document consists of **10** printed pages and **2** blank pages.

DC (ST/SW) 105812/3
© UCLES 2016

CAMBRIDGE
International Examinations

[Turn over

PLATINUM
BUSINESS ACADEMY
0777898626

BLANK PAGE

PLATINUM BUSINESS ACADEMY
0777898626

Before you proceed, read carefully through the **whole** of Question 1 and Question 2.

Plan the use of the **two hours** to make sure that you finish all the work that you would like to do.

If you have enough time, consider how you can improve the accuracy of your results, for example by obtaining and recording one or more additional measurements.

You will **gain marks** for recording your results according to the instructions.

1 Yeast cells use enzymes to hydrolyse (break down) glucose, releasing carbon dioxide. The release of carbon dioxide can be used to measure the activity of yeast cells.

You are required to investigate the effect of temperature (independent variable) on the activity of a yeast cell suspension.

You are provided with:

labelled	contents	hazard	volume/cm^3
Y	yeast cell suspension with glucose added	none	100

(a) **(i)** You will need to test the activity of a yeast cell suspension at the temperature of the room.

Use the thermometer to measure the temperature of the room.

temperature ..... [1]

(ii) You will also need to test the activity of a yeast cell suspension at the maximum temperature of 60 °C.

State the **other** temperatures you will use in your investigation.

.....[1]

PLATINUM
BUSINESS ACADEMY
0777898626

Proceed as follows:

Read step 1 to step 11.

1. Put 10 cm^3 of the yeast cell suspension, **Y**, into a test-tube labelled with the temperature of the room you recorded in **(a)(i)**.

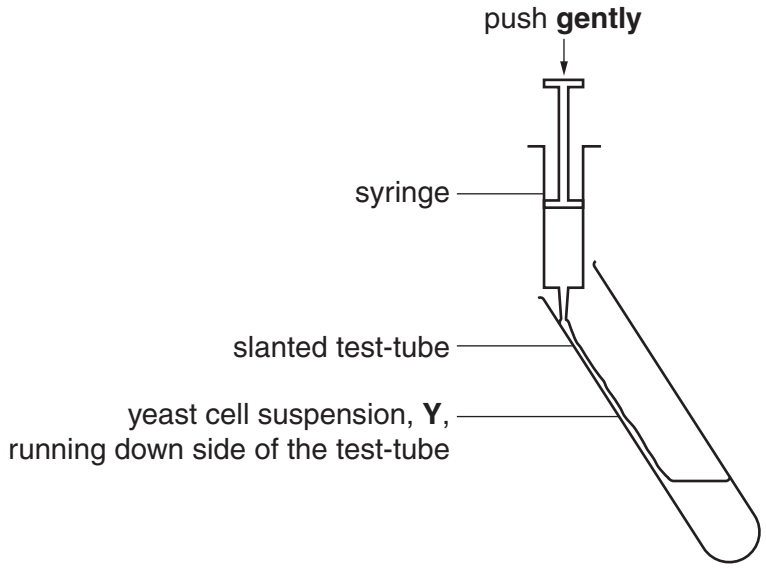

Fig. 1.1

2. Position the open end of the syringe so that it touches the side of the test-tube as shown in Fig. 1.1.

3. Gently press the plunger of the syringe so that the yeast cell suspension runs down the side of the test-tube to the bottom with as little foam as possible being formed.

4. Put this test-tube in the test-tube rack.

5. Repeat step 1 to step 4 for each of the other temperatures you will use in your investigation.

6. Label the beakers with the temperatures you will use in your investigation and set these up as water-baths ready for step 7.

7. Put the test-tube labelled 60 °C into the water-bath at that temperature.

8. Repeat step 7 for each of the labelled test-tubes.

9. Maintain the temperatures of the water-baths for 15 minutes.

10. After 15 minutes, stop timing, take the test-tubes out of each water-bath and put them in the test-tube rack.

11. Measure the height of the foam above the level of the yeast cell suspension in each of the test-tubes.

    Record your results in **(a)(iii)**.

PLATINUM
BUSINESS ACADEMY
0777898626

(iii) Prepare the space below and record your results.

[5]

(iv) Identify **two** significant sources of error in this investigation.

.....

.....

.....

.....

.....[2]

(v) Describe how you could set up a control for this investigation.

.....

.....

.....[1]

PLATINUM
BUSINESS ACADEMY
0777898626

(vi) Explain how the temperature affected the enzymes in the yeast cell suspension.

.....

.....

.....

.....

.....[2]

(vii) This procedure investigated the effect of temperature on the activity of a yeast cell suspension.

To modify this procedure for investigating another variable, the independent variable (temperature), would need to be standardised.

Describe how the temperature could be standardised.

.....

.....

Now consider how you would modify this procedure to investigate the effect of **pH** on the activity of a yeast cell suspension.

Describe how this independent variable, **pH**, could be investigated.

.....

.....

.....

.....

.....[3]

PLATINUM BUSINESS ACADEMY
0777898626

(b) A student investigated the effect of concentration of glucose solution on the activity of a yeast cell suspension. The volume of carbon dioxide released was measured.
All other variables were standardised.

The results of the student's investigation are shown in Table 1.1.

Table 1.1

percentage concentration of glucose solution	volume of CO_2 released / cm^3
0.5	0.6
1.0	2.8
2.0	4.5
4.0	5.3
8.0	6.2

You are required to use a sharp pencil for graphs.

(i)

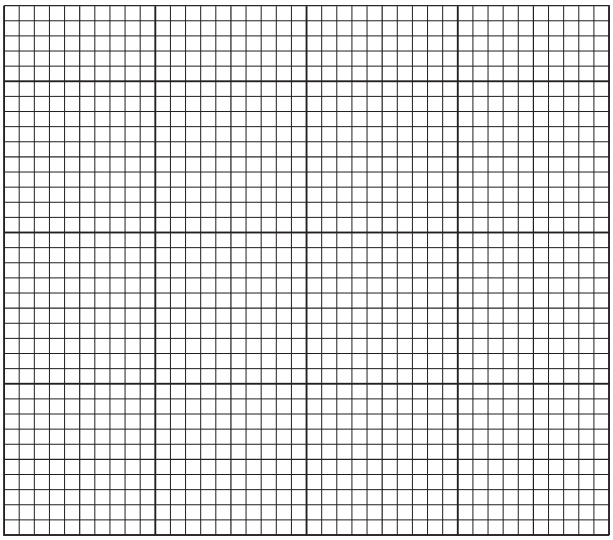

Plot a graph of the data shown in Table 1.1.

[4]

(ii) Use your graph to estimate the volume of CO_2 released at 3.5% concentration of glucose solution.

volume ..... cm^3 [1]

[Total: 20]

PLATINUM
BUSINESS ACADEMY
0777898626

2 **M1** is a slide of a stained transverse section through a plant leaf.

You are not expected to be familiar with this specimen.

You are required to use a sharp pencil for drawings.

(a)

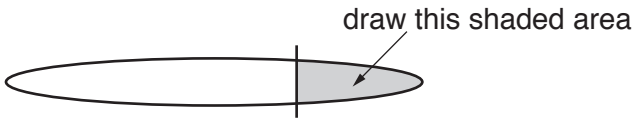

Fig. 2.1

You are expected to draw the correct shape and proportions of the different tissues.

(i) Draw a large plan diagram of the part of the leaf as shown by the shaded area in Fig. 2.1, to include observable features and **two** vascular bundles.

Use **one** ruled label line and label to identify the xylem.

[5]

PLATINUM
BUSINESS ACADEMY
0777898626

(ii) Within this leaf on **M1** canals are situated between the vascular bundles.
The canals are each made up of a circular group of cells surrounding a lumen.

Select one canal and observe the innermost ring of cells surrounding the lumen.

Select **one** group of **four** adjacent (touching) cells.
Each cell of the group must touch at least one other cell.

Make a large drawing of this group of **four** cells.

Use **one** ruled label line and label to identify the cell wall of **one** cell.

[5]

PLATINUM BUSINESS ACADEMY
0777898626

(b)

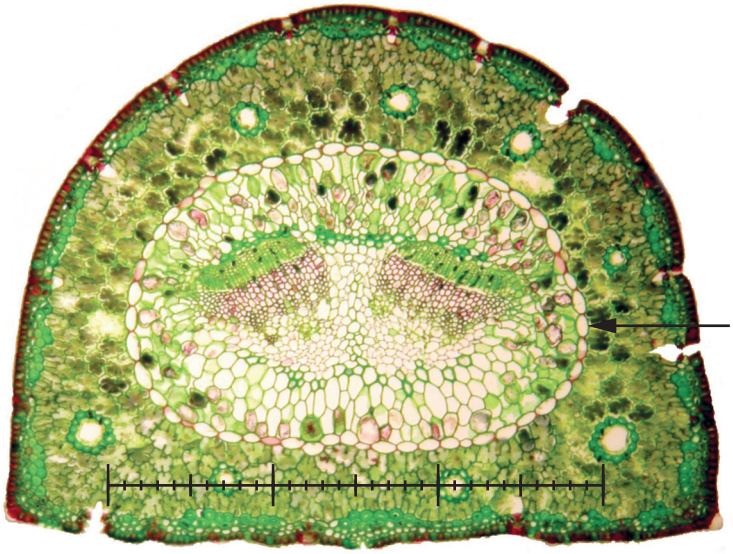

Fig. 2.2

Fig. 2.2 is a photomicrograph of a stained transverse section through a leaf from a different type of plant.
You are not expected to be familiar with this specimen.

A student calibrated the eyepiece graticule in a light microscope using a stage micrometer scale so that the actual length of the vascular bundle could be found.

The calibration was: one eyepiece graticule unit equal to 29.5 μm.

Fig. 2.2 shows a photomicrograph taken using the same microscope with the same lenses as the student.

Use the calibration of the eyepiece graticule and Fig. 2.2 to calculate the actual length of the vascular bundle.

You may lose marks if you do not show your working or if you do not use appropriate units.

[4]

PLATINUM
BUSINESS ACADEMY
0777898626

(c) **(i)** Prepare the space below so that it is suitable for you to record observable differences between the leaf on **M1** and the leaf in Fig. 2.2.

Record your observations in the space you have prepared.

[4]

(ii) The leaf on **M1** and the leaf in Fig. 2.2 both grow in dry habitats.

Suggest **one** observable feature shown by **both** the leaf on **M1** and the leaf in Fig. 2.2 which supports the conclusion that these plants grow in dry conditions.

Explain how **this** feature may help the plants grow in dry conditions.

feature .....

explanation .....[2]

[Total: 20]

PLATINUM
BUSINESS ACADEMY
0777898626

BLANK PAGE

Permission to reproduce items where third-party owned material protected by copyright is included has been sought and cleared where possible. Every reasonable effort has been made by the publisher (UCLES) to trace copyright holders, but if any items requiring clearance have unwittingly been included, the publisher will be pleased to make amends at the earliest possible opportunity.

To avoid the issue of disclosure of answer-related information to candidates, all copyright acknowledgements are reproduced online in the Cambridge International Examinations Copyright Acknowledgements Booklet. This is produced for each series of examinations and is freely available to download at www.cie.org.uk after the live examination series.

Cambridge International Examinations is part of the Cambridge Assessment Group. Cambridge Assessment is the brand name of University of Cambridge Local Examinations Syndicate (UCLES), which is itself a department of the University of Cambridge.

© UCLES 2016